Reading a Bar Graph Name:

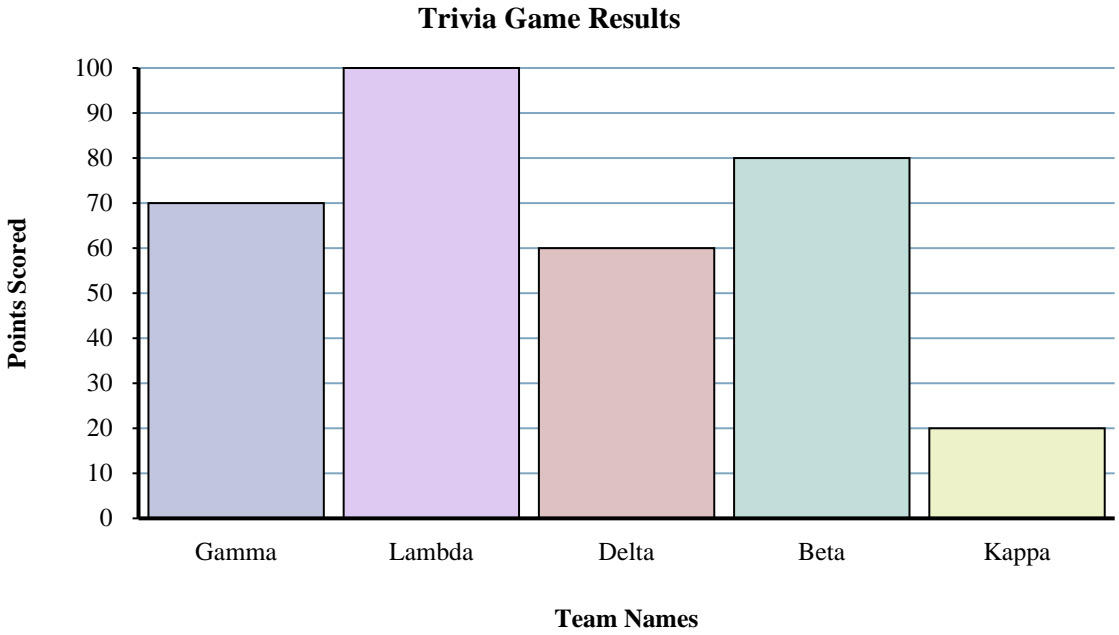

At the 'Brain Drain' championships teams earned points for answering trivia questions. Their final scores are shown below. Use the graph to answer the questions.

1) How many points did team Lambda score?

2) Did team Gamma or team Delta score fewer points?

3) What is the difference in the number of points Kappa scored and the number Delta scored?

4) How many more points did team Beta score than team Kappa?

5) What is the total number of points earned in the game?

6) Did team Lambda or team Delta score more points?

7) Which team scored 80 points?

8) How many fewer points did team Kappa score than team Gamma?

9) Which team scored the most points?

10) Which team scored the fewest points?

Answers

1. _____
2. _____
3. _____
4. _____
5. _____
6. _____
7. _____
8. _____
9. _____
10. _____

Reading a Bar Graph

Name: **Answer Key**

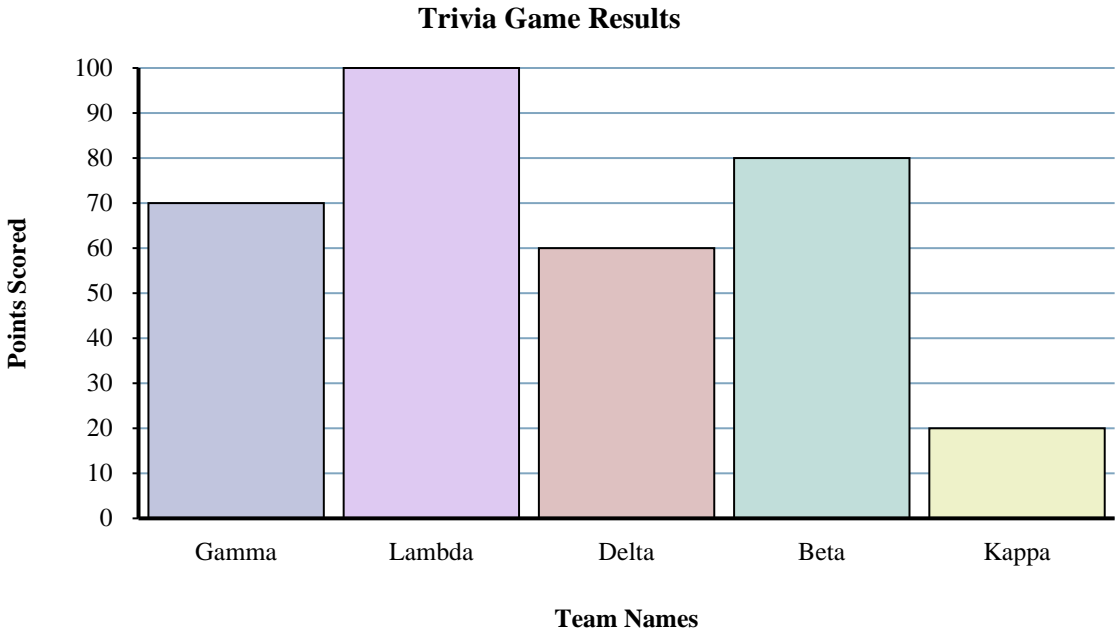

At the 'Brain Drain' championships teams earned points for answering trivia questions. Their final scores are shown below. Use the graph to answer the questions.

1) How many points did team Lambda score?

2) Did team Gamma or team Delta score fewer points?

3) What is the difference in the number of points Kappa scored and the number Delta scored?

4) How many more points did team Beta score than team Kappa?

5) What is the total number of points earned in the game?

6) Did team Lambda or team Delta score more points?

7) Which team scored 80 points?

8) How many fewer points did team Kappa score than team Gamma?

9) Which team scored the most points?

10) Which team scored the fewest points?

Answers

1. **100**
2. **Delta**
3. **40**
4. **60**
5. **330**
6. **Lambda**
7. **Beta**
8. **50**
9. **Lambda**
10. **Kappa**

1-10	90	80	70	60	50	40	30	20	10	0